# Functions

A function arises when one quantity depends on another. Many everyday relationships between variables can be expressed as functions.

**Example** Consider the volume of a cylindrical glass with radius = 1 inch. We have a formula for the volume; $V = \pi r^2 h = \pi h \ \ in^3$, where h is the height of the glass in inches and $r = 1$ is the radius.
We see that the value of the volume depends on the height, $h$; V is a function of $h$. We sometimes indicate that the value of $V$ depends on the value of $h$, by writing the formula as

$$\boxed{V(h) = \pi h \ \ in^3.}$$

# Functions

A function arises when one quantity depends on another. Many everyday relationships between variables can be expressed as functions.

**Example** Consider the volume of a cylindrical glass with radius = 1 inch. We have a formula for the volume; $V = \pi r^2 h = \pi h \quad in^3$, where h is the height of the glass in inches and $r = 1$ is the radius.
We see that the value of the volume depends on the height, $h$; V is a function of $h$. We sometimes indicate that the value of $V$ depends on the value of $h$, by writing the formula as

$$\boxed{V(h) = \pi h \quad in^3.}$$

- **Example**

# Functions

A function arises when one quantity depends on another. Many everyday relationships between variables can be expressed as functions.

**Example** Consider the volume of a cylindrical glass with radius = 1 inch. We have a formula for the volume; $V = \pi r^2 h = \pi h \quad in^3$, where h is the height of the glass in inches and $r = 1$ is the radius.
We see that the value of the volume depends on the height, $h$; V is a function of $h$. We sometimes indicate that the value of $V$ depends on the value of $h$, by writing the formula as

$$\boxed{V(h) = \pi h \quad in^3.}$$

- **Example**
- When $h = 2, \quad V = V(2) =$

# Functions

A function arises when one quantity depends on another. Many everyday relationships between variables can be expressed as functions.

**Example** Consider the volume of a cylindrical glass with radius = 1 inch. We have a formula for the volume; $V = \pi r^2 h = \pi h \quad in^3$, where h is the height of the glass in inches and $r = 1$ is the radius.
We see that the value of the volume depends on the height, $h$; V is a function of $h$. We sometimes indicate that the value of $V$ depends on the value of $h$, by writing the formula as

$$\boxed{V(h) = \pi h \quad in^3.}$$

- **Example**
- When $h = 2, \quad V = V(2) =$
- When $h = 2, \quad V = V(2) = 2\pi \approx 6.28$

# Functions

A function arises when one quantity depends on another. Many everyday relationships between variables can be expressed as functions.

**Example** Consider the volume of a cylindrical glass with radius = 1 inch. We have a formula for the volume; $V = \pi r^2 h = \pi h \quad in^3$, where h is the height of the glass in inches and $r = 1$ is the radius.
We see that the value of the volume depends on the height, $h$; V is a function of $h$. We sometimes indicate that the value of $V$ depends on the value of $h$, by writing the formula as

$$\boxed{V(h) = \pi h \quad in^3.}$$

- **Example**
- When $h = 2, \quad V = V(2) =$
- When $h = 2, \quad V = V(2) = 2\pi \approx 6.28$
- **Example**

# Functions

A function arises when one quantity depends on another. Many everyday relationships between variables can be expressed as functions.

**Example** Consider the volume of a cylindrical glass with radius = 1 inch. We have a formula for the volume; $V = \pi r^2 h = \pi h \quad in^3$, where h is the height of the glass in inches and $r = 1$ is the radius.
We see that the value of the volume depends on the height, $h$; V is a function of $h$. We sometimes indicate that the value of $V$ depends on the value of $h$, by writing the formula as

$$\boxed{V(h) = \pi h \quad in^3.}$$

- **Example**
- When $h = 2, \quad V = V(2) =$
- When $h = 2, \quad V = V(2) = 2\pi \approx 6.28$
- **Example**
- When $h = 3, V = V(3) =$

# Functions

A function arises when one quantity depends on another. Many everyday relationships between variables can be expressed as functions.

**Example** Consider the volume of a cylindrical glass with radius = 1 inch. We have a formula for the volume; $V = \pi r^2 h = \pi h \quad in^3$, where h is the height of the glass in inches and $r = 1$ is the radius.
We see that the value of the volume depends on the height, $h$; V is a function of $h$. We sometimes indicate that the value of $V$ depends on the value of $h$, by writing the formula as

$$\boxed{V(h) = \pi h \quad in^3.}$$

- **Example**
- When $h = 2, \quad V = V(2) =$
- When $h = 2, \quad V = V(2) = 2\pi \approx 6.28$
- **Example**
- When $h = 3, V = V(3) =$
- When $h = 3, V = V(3) = 3\pi$

# Piecewise Defined functions

**Example** The cost of (short-term) parking at South Bend airport depends on how long you leave your car in the short term lot. The parking rates are described in the following table:

| | |
|---|---|
| First 30 minutes | Free |
| 31-60 minutes | \$2 |
| Each additional hour | \$2 |
| 24 hour maximum rate | \$13 |

# Piecewise Defined functions

**Example** The cost of (short-term) parking at South Bend airport depends on how long you leave your car in the short term lot. The parking rates are described in the following table:

| | |
|---|---|
| First 30 minutes | Free |
| 31-60 minutes | \$2 |
| Each additional hour | \$2 |
| 24 hour maximum rate | \$13 |

- The amount we pay depends on the amount of time our car stays in the lot so cost (C) is a function of time (t).

# Piecewise Defined functions

**Example** The cost of (short-term) parking at South Bend airport depends on how long you leave your car in the short term lot. The parking rates are described in the following table:

| | |
|---|---|
| First 30 minutes | Free |
| 31-60 minutes | \$2 |
| Each additional hour | \$2 |
| 24 hour maximum rate | \$13 |

- The amount we pay depends on the amount of time our car stays in the lot so cost (C) is a function of time (t).
- We can give a formula for the cost in terms of time, piece by piece(no single formula):

$$C(t) = \begin{cases} \$0 & 0 \leq t \leq 0.5\ hr. \\ \$2 & 0.5\ hr. < t \leq 1\ hr. \\ \$4 & 1\ hr. < t \leq 2\ hr. \\ \$6 & 2\ hr. < t \leq 3hr. \\ \$8 & 3\ hr. < t \leq 4\ hr. \\ \$10 & 4\ hr. < t \leq 5\ hr. \\ \$12 & 5\ hr. < t \leq 6\ hr. \\ \$13 & 6\ hr. < t \leq 24\ hr. \\ \$13 + \text{cost of towing} & t > 24\ hr. \end{cases}$$

# Definition of Function

**Definition** A function $f$ is a rule which assigns to each element $x$ of a set $D$, exactly one element, $f(x)$, of a set $E$. The **Domain** of a function $f$ is the set $D$, the set of all values of $x$, for which $f(x)$ is defined. The **Range** of the function $f$ is the set of all elements of the target set $E$ which have the form $f(x)$, for some $x$ in D.

We can represent functions in **four ways**,

# Definition of Function

**Definition** A function $f$ is a rule which assigns to each element $x$ of a set $D$, exactly one element, $f(x)$, of a set $E$. The **Domain** of a function $f$ is the set $D$, the set of all values of $x$, for which $f(x)$ is defined. The **Range** of the function $f$ is the set of all elements of the target set $E$ which have the form $f(x)$, for some $x$ in D.

We can represent functions in **four ways**,

- **verbally**(a description in words),

# Definition of Function

**Definition** A function $f$ is a rule which assigns to each element $x$ of a set $D$, exactly one element, $f(x)$, of a set $E$. The **Domain** of a function $f$ is the set $D$, the set of all values of $x$, for which $f(x)$ is defined. The **Range** of the function $f$ is the set of all elements of the target set $E$ which have the form $f(x)$, for some $x$ in D.

We can represent functions in **four ways**,

- **verbally**(a description in words),
- **visually**(a set theoretic picture or a graph on the xy-plane),

# Definition of Function

**Definition** A function $f$ is a rule which assigns to each element $x$ of a set $D$, exactly one element, $f(x)$, of a set $E$. The **Domain** of a function $f$ is the set $D$, the set of all values of $x$, for which $f(x)$ is defined. The **Range** of the function $f$ is the set of all elements of the target set $E$ which have the form $f(x)$, for some $x$ in D.

We can represent functions in **four ways**,

- **verbally**(a description in words),
- **visually**(a set theoretic picture or a graph on the xy-plane),
- **numerically**(using a table of values) and

# Definition of Function

**Definition** A function $f$ is a rule which assigns to each element $x$ of a set $D$, exactly one element, $f(x)$, of a set $E$. The **Domain** of a function $f$ is the set $D$, the set of all values of $x$, for which $f(x)$ is defined. The **Range** of the function $f$ is the set of all elements of the target set $E$ which have the form $f(x)$, for some $x$ in D.

We can represent functions in **four ways**,

- **verbally**(a description in words),
- **visually**(a set theoretic picture or a graph on the xy-plane),
- **numerically**(using a table of values) and
- **algebraically**(by an explicit formula).

# Algebraic Representation, Domain, Range

All of the functions that we will consider in this course will have a numerical domain and range. Most can be described by giving a a formula for $f(x)$, as in Ex. 1 and 2.

Given a formula for $f$, unless otherwise specified, the **domain** is the set of all real numbers for which the formula makes sense $= \{x \in \mathbb{R} | f(x) \text{ exists}\}$.

**range**: set of all numbers of the form $f(x) = \{f(x) | x \in \text{Domain of } f\}$.

**Example** Let $f(x) = \frac{x^2}{x-1}$. What is the domain of $f$?

What is $f(1 + \frac{1}{100})$?

What is $f(1 + h)$?

What is $\frac{f(0+h)-f(0)}{h}$?

# Algebraic Representation, Domain, Range

All of the functions that we will consider in this course will have a numerical domain and range. Most can be described by giving a a formula for $f(x)$, as in Ex. 1 and 2.

Given a formula for $f$, unless otherwise specified, the **domain** is the set of all real numbers for which the formula makes sense $= \{x \in \mathbb{R} | f(x) \text{ exists}\}$.

**range**: set of all numbers of the form $f(x) = \{f(x) | x \in \text{Domain of } f\}$.

**Example** Let $f(x) = \frac{x^2}{x-1}$. What is the domain of $f$?

- Domain of $f$ = all $x$ for which $x - 1 \neq 0$,

What is $f(1 + \frac{1}{100})$?

What is $f(1 + h)$?

What is $\frac{f(0+h)-f(0)}{h}$?

# Algebraic Representation, Domain, Range

All of the functions that we will consider in this course will have a numerical domain and range. Most can be described by giving a a formula for $f(x)$, as in Ex. 1 and 2.

Given a formula for $f$, unless otherwise specified, the **domain** is the set of all real numbers for which the formula makes sense $= \{x \in \mathbb{R} | f(x) \text{ exists}\}$.

**range**: set of all numbers of the form $f(x) = \{f(x) | x \in \text{Domain of } f\}$.

**Example** Let $f(x) = \frac{x^2}{x-1}$. What is the domain of $f$?

- Domain of $f$ = all $x$ for which $x - 1 \neq 0$,
- = all real $x$ except 1.

What is $f(1 + \frac{1}{100})$?

What is $f(1 + h)$?

What is $\frac{f(0+h)-f(0)}{h}$?

# Algebraic Representation, Domain, Range

All of the functions that we will consider in this course will have a numerical domain and range. Most can be described by giving a a formula for $f(x)$, as in Ex. 1 and 2.

Given a formula for $f$, unless otherwise specified, the **domain** is the set of all real numbers for which the formula makes sense $= \{x \in \mathbb{R} | f(x) \text{ exists}\}$.

**range**: set of all numbers of the form $f(x) = \{f(x) | x \in \text{Domain of } f\}$.

**Example** Let $f(x) = \frac{x^2}{x-1}$. What is the domain of $f$?

- Domain of $f$ = all $x$ for which $x - 1 \neq 0$,
- = all real $x$ except 1.

What is $f(1 + \frac{1}{100})$?

- $f(1 + \frac{1}{100}) = \frac{(1+\frac{1}{100})^2}{1+\frac{1}{100}-1} = \frac{(1+\frac{1}{100})^2}{\frac{1}{100}}$

What is $f(1 + h)$?

What is $\frac{f(0+h)-f(0)}{h}$?

# Algebraic Representation, Domain, Range

All of the functions that we will consider in this course will have a numerical domain and range. Most can be described by giving a a formula for $f(x)$, as in Ex. 1 and 2.

Given a formula for $f$, unless otherwise specified, the **domain** is the set of all real numbers for which the formula makes sense $= \{x \in \mathbb{R} | f(x) \text{ exists}\}$.

**range**: set of all numbers of the form $f(x) = \{f(x) | x \in \text{Domain of } f\}$.

**Example** Let $f(x) = \frac{x^2}{x-1}$. What is the domain of $f$?

- Domain of $f$ = all $x$ for which $x - 1 \neq 0$,
- = all real $x$ except 1.

What is $f(1 + \frac{1}{100})$?

- $f(1 + \frac{1}{100}) = \frac{(1+\frac{1}{100})^2}{1+\frac{1}{100}-1} = \frac{(1+\frac{1}{100})^2}{\frac{1}{100}}$
- $= (1 + \frac{2}{100} + \frac{1}{10000})(100) = (1.0201)(100) = 102.01$.

What is $f(1 + h)$?

What is $\frac{f(0+h)-f(0)}{h}$?

# Algebraic Representation, Domain, Range

All of the functions that we will consider in this course will have a numerical domain and range. Most can be described by giving a a formula for $f(x)$, as in Ex. 1 and 2.

Given a formula for $f$, unless otherwise specified, the **domain** is the set of all real numbers for which the formula makes sense $= \{x \in \mathbb{R} | f(x) \text{ exists}\}$.

**range**: set of all numbers of the form $f(x) = \{f(x) | x \in \text{Domain of } f\}$.

**Example** Let $f(x) = \frac{x^2}{x-1}$. What is the domain of $f$?

- Domain of $f$ = all $x$ for which $x - 1 \neq 0$,
- = all real $x$ except 1.

What is $f(1 + \frac{1}{100})$?

- $f(1 + \frac{1}{100}) = \frac{(1+\frac{1}{100})^2}{1+\frac{1}{100}-1} = \frac{(1+\frac{1}{100})^2}{\frac{1}{100}}$
- $= (1 + \frac{2}{100} + \frac{1}{10000})(100) = (1.0201)(100) = 102.01$.

What is $f(1 + h)$?

- $f(1 + h) = \frac{(1+h)^2}{1+h-1} = \frac{(1+2h+h^2)}{h}$.

What is $\frac{f(0+h)-f(0)}{h}$?

# Algebraic Representation, Domain, Range

All of the functions that we will consider in this course will have a numerical domain and range. Most can be described by giving a a formula for $f(x)$, as in Ex. 1 and 2.

Given a formula for $f$, unless otherwise specified, the **domain** is the set of all real numbers for which the formula makes sense $= \{x \in \mathbb{R} | f(x) \text{ exists}\}$.

**range**: set of all numbers of the form $f(x) = \{f(x) | x \in \text{Domain of } f\}$.

**Example** Let $f(x) = \frac{x^2}{x-1}$. What is the domain of $f$?

- Domain of $f$ = all $x$ for which $x - 1 \neq 0$,
- = all real $x$ except 1.

What is $f(1 + \frac{1}{100})$?

- $f(1 + \frac{1}{100}) = \frac{(1+\frac{1}{100})^2}{1+\frac{1}{100}-1} = \frac{(1+\frac{1}{100})^2}{\frac{1}{100}}$
- $= (1 + \frac{2}{100} + \frac{1}{10000})(100) = (1.0201)(100) = 102.01.$

What is $f(1 + h)$?

- $f(1 + h) = \frac{(1+h)^2}{1+h-1} = \frac{(1+2h+h^2)}{h}$.

What is $\frac{f(0+h)-f(0)}{h}$?

- $\frac{f(0+h)-f(0)}{h} = \frac{f(h)-f(0)}{h} = \frac{\frac{h^2}{h-1} - \frac{0^2}{-1}}{h} = \frac{h^2}{(h-1)h} = \frac{h}{h-1}$.

# Absolute Value Function

**Note** that $f(x) = |x|$ is really a piecewise defined function with formula:

$$f(x) = \begin{cases} -x & x \leq 0 \\ x & x > 0 \end{cases} .$$

**Example** Write $h(x) = |x - 1|$ as a piecewise defined function.

# Absolute Value Function

**Note** that $f(x) = |x|$ is really a piecewise defined function with formula:

$$f(x) = \begin{cases} -x & x \leq 0 \\ x & x > 0 \end{cases} .$$

**Example** Write $h(x) = |x - 1|$ as a piecewise defined function.

- Replacing $x$ by $(x - 1)$ in the definition of the absolute value function above, we get

$$h(x) = |x - 1| = \begin{cases} -(x-1) & (x-1) \leq 0 \\ (x-1) & (x-1) > 0 \end{cases} .$$

# Absolute Value Function

**Note** that $f(x) = |x|$ is really a piecewise defined function with formula:

$$f(x) = \begin{cases} -x & x \leq 0 \\ x & x > 0 \end{cases} .$$

**Example** Write $h(x) = |x - 1|$ as a piecewise defined function.

- Replacing $x$ by $(x - 1)$ in the definition of the absolute value function above, we get

$$h(x) = |x - 1| = \begin{cases} -(x-1) & (x-1) \leq 0 \\ (x-1) & (x-1) > 0 \end{cases} .$$

- Working through the details, we get

$$h(x) = |x - 1| = \begin{cases} 1 - x & x \leq 1 \\ (x-1) & x > 1 \end{cases} .$$

# Graphs on the Cartesian Plane.

(Please review, graphing and functions in your online homework.)
When we give a formula, for a function of $x$, $f(x)$, we can **associate an equation** to the function $y = f(x)$.
$x$ is a variable, called the **independent variable**.
$y$ is called a **dependent variable.**
**The graph of a function** $f$, with associated formula $f(x)$, is the set of all points $(x, y)$ on the xy-plane that satisfy the equation $y = f(x)$. This is just a picture of all points of the form $(x, f(x))$ on the plane.
The **domain** of a function can be identified from the graph as the set of all values of $x$ for which a vertical line through $x$ cuts the graph (the values of $x$ on the graph).
The **range** of a function can be identified from the graph as the set of all values of $y$ for which a horizontal line through $y$ cuts through the graph (the values of $y$ on the graph).
You should already be very familiar with the graphs shown in the catalogue at the end of the lecture.

# $y = \sqrt{x}$

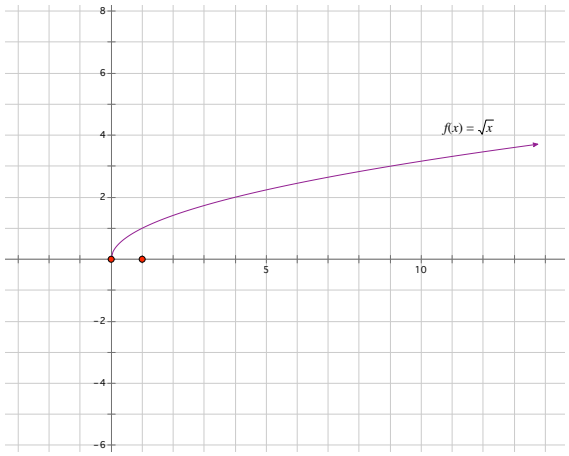

**Example** If $f(x) = \sqrt{x}$, use the graph of the function to identify the domain and range of $f$?

# $y = \sqrt{x}$

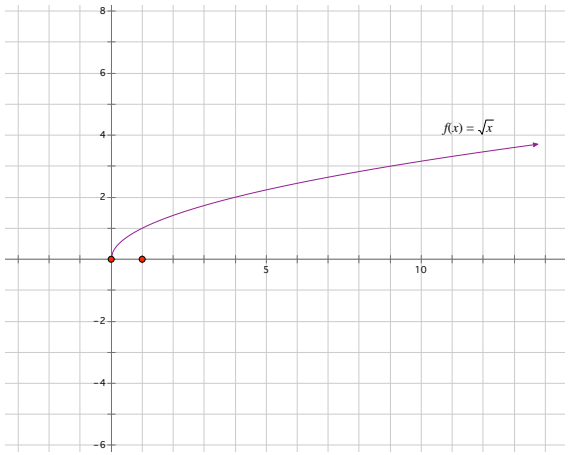

**Example** If $f(x) = \sqrt{x}$, use the graph of the function to identify the domain and range of $f$?

- Domain = set of $x$ values on the graph = $\{x | x \geq 0\}$.

# $y = \sqrt{x}$

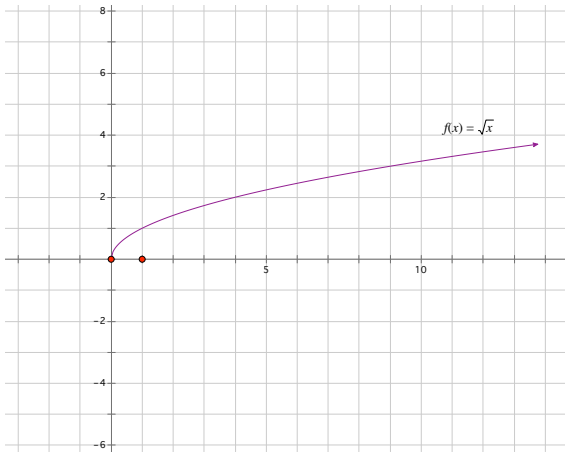

**Example** If $f(x) = \sqrt{x}$, use the graph of the function to identify the domain and range of $f$?

- Domain = set of $x$ values on the graph = $\{x|x \geq 0\}$.
- Range = set of $y$ values on the graph = $\{y|y \geq 0\}$.

# Graphing general equations

**Graphing general equations** : We can plot the points on any curve defined by an equation in x and y on the xy-plane. However, we cannot always solve for $y$ uniquely in such equations and the graph may not be the graph of a function of the form $y = f(x)$.

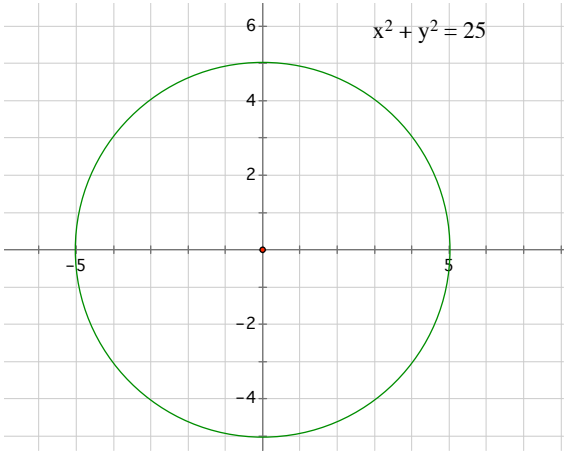

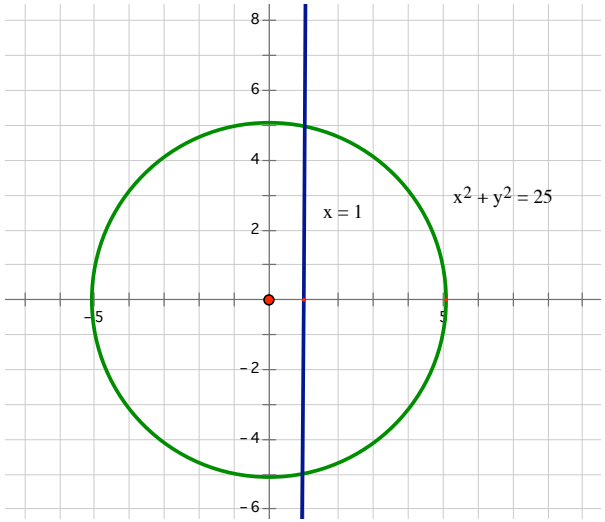

**Example** the graph of the equation of a circle of radius 5 with center at $(0, 0)$ is shown on the left below:

# Vertical Line Test

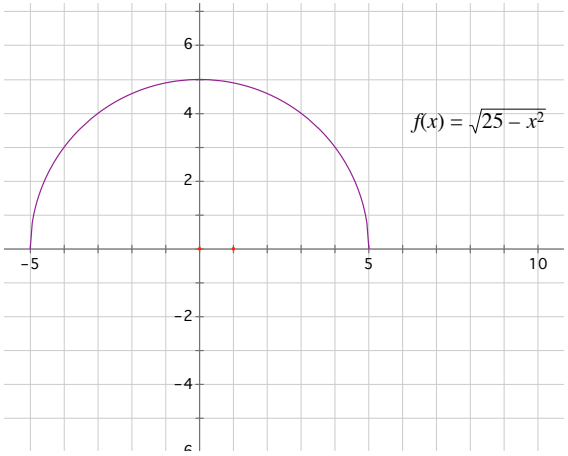

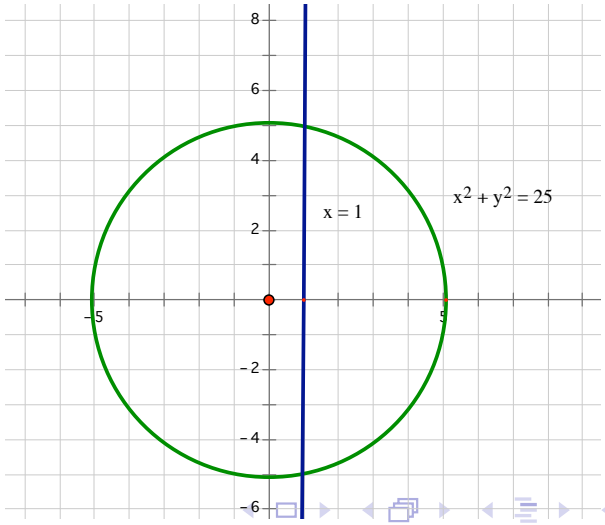

**Vertical Line Test (VLT)** The graph of an equation passes the vertical line test if each vertical line cuts the graph at most once.

**If the graph of an equation passes the Vertical Line Test (VLT) then it is the graph of a function** (to each x-value, there corresponds at most one $y$-value on the graph), if we can solve for $y$ in terms of $x$, we will get the equation corresponding to the function: $y = f(x)$.

# Vertical Line Test

**Vertical Line Test (VLT)** The graph of an equation passes the vertical line test if each vertical line cuts the graph at most once.

**If the graph of an equation passes the Vertical Line Test (VLT) then it is the graph of a function** (to each x-value, there corresponds at most one $y$-value on the graph), if we can solve for $y$ in terms of $x$, we will get the equation corresponding to the function: $y = f(x)$.

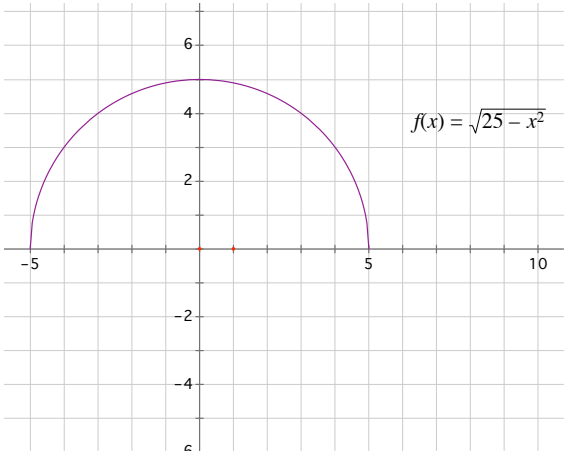

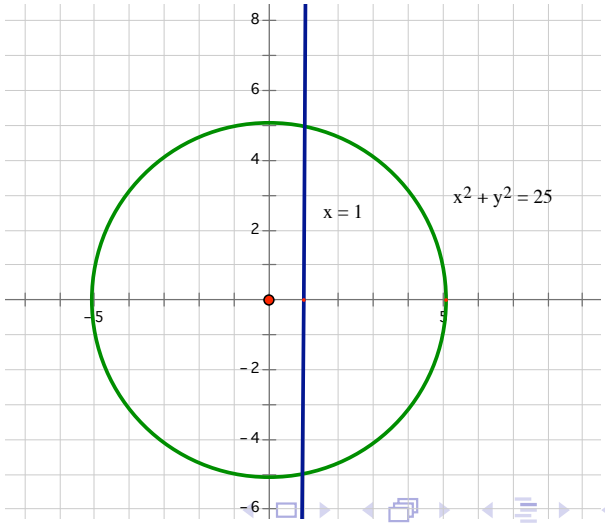

- Clearly the graph of the equation $x^2 + y^2 = 25$ does not pass the vertical line test (see the vertical line drawn in the picture on the right below)

# Vertical Line Test

**Vertical Line Test (VLT)** The graph of an equation passes the vertical line test if each vertical line cuts the graph at most once.

**If the graph of an equation passes the Vertical Line Test (VLT) then it is the graph of a function** (to each x-value, there corresponds at most one $y$-value on the graph), if we can solve for $y$ in terms of $x$, we will get the equation corresponding to the function: $y = f(x)$.

- Clearly the graph of the equation $x^2 + y^2 = 25$ does not pass the vertical line test (see the vertical line drawn in the picture on the right below)
- On the other hand the upper half of the above circle does pass the VLT and is the graph of the function, $f(x) = \sqrt{25 - x^2}$.

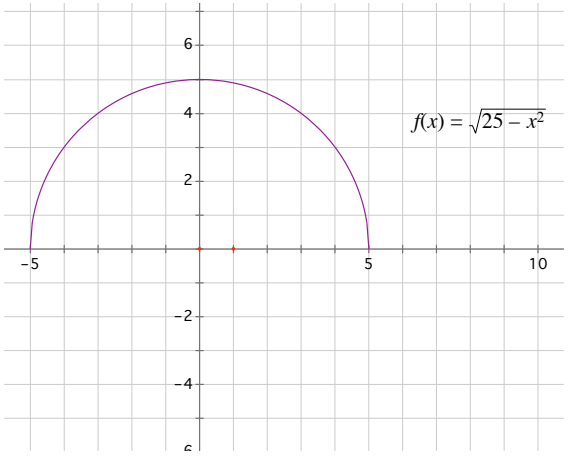


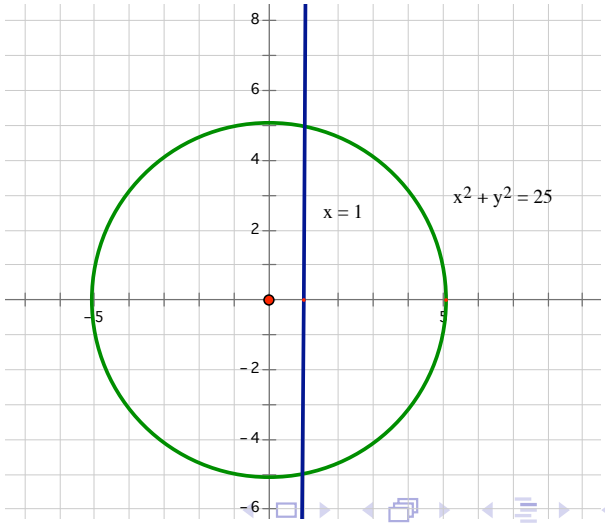

# Graphing Techniques

We can use our small catalogue of graphs from the appendix to graph many functions, by taking note of how graphs change with the transformations listed below:

Vertical and Horizontal Shifts

**VERTICAL AND HORIZONTAL SHIFTS** Suppose $c > 0$. To obtain the graph of

$y = f(x) + c$, shift the graph of $y = f(x)$ a distance $c$ units upward

$y = f(x) - c$, shift the graph of $y = f(x)$ a distance $c$ units downward

$y = f(x - c)$, shift the graph of $y = f(x)$ a distance $c$ units to the right

$y = f(x + c)$, shift the graph of $y = f(x)$ a distance $c$ units to the left

**Example** Sketch the graph of the equation $y = x^2 - 6x + 14$.

# Graphing Techniques

We can use our small catalogue of graphs from the appendix to graph many functions, by taking note of how graphs change with the transformations listed below:

Vertical and Horizontal Shifts

**VERTICAL AND HORIZONTAL SHIFTS** Suppose $c > 0$. To obtain the graph of

$y = f(x) + c$, shift the graph of $y = f(x)$ a distance $c$ units upward

$y = f(x) - c$, shift the graph of $y = f(x)$ a distance $c$ units downward

$y = f(x - c)$, shift the graph of $y = f(x)$ a distance $c$ units to the right

$y = f(x + c)$, shift the graph of $y = f(x)$ a distance $c$ units to the left

**Example** Sketch the graph of the equation $y = x^2 - 6x + 14$.

- $y = x^2 - 6x + 14 = \left[x^2 - 6x + \left(\frac{-6}{2}\right)^2\right] - \left(\frac{-6}{2}\right)^2 + 14$

# Graphing Techniques

We can use our small catalogue of graphs from the appendix to graph many functions, by taking note of how graphs change with the transformations listed below:

Vertical and Horizontal Shifts

**VERTICAL AND HORIZONTAL SHIFTS** Suppose $c > 0$. To obtain the graph of

$y = f(x) + c$, shift the graph of $y = f(x)$ a distance $c$ units upward

$y = f(x) - c$, shift the graph of $y = f(x)$ a distance $c$ units downward

$y = f(x - c)$, shift the graph of $y = f(x)$ a distance $c$ units to the right

$y = f(x + c)$, shift the graph of $y = f(x)$ a distance $c$ units to the left

**Example** Sketch the graph of the equation $y = x^2 - 6x + 14$.

- $y = x^2 - 6x + 14 = \left[x^2 - 6x + \left(\frac{-6}{2}\right)^2\right] - \left(\frac{-6}{2}\right)^2 + 14$
- $= [x - 6x + 9] + 5 = (x - 3)^2 + 5$

# Graphing Techniques

We can use our small catalogue of graphs from the appendix to graph many functions, by taking note of how graphs change with the transformations listed below:

Vertical and Horizontal Shifts

**VERTICAL AND HORIZONTAL SHIFTS** Suppose $c > 0$. To obtain the graph of

$y = f(x) + c$, shift the graph of $y = f(x)$ a distance $c$ units upward

$y = f(x) - c$, shift the graph of $y = f(x)$ a distance $c$ units downward

$y = f(x - c)$, shift the graph of $y = f(x)$ a distance $c$ units to the right

$y = f(x + c)$, shift the graph of $y = f(x)$ a distance $c$ units to the left

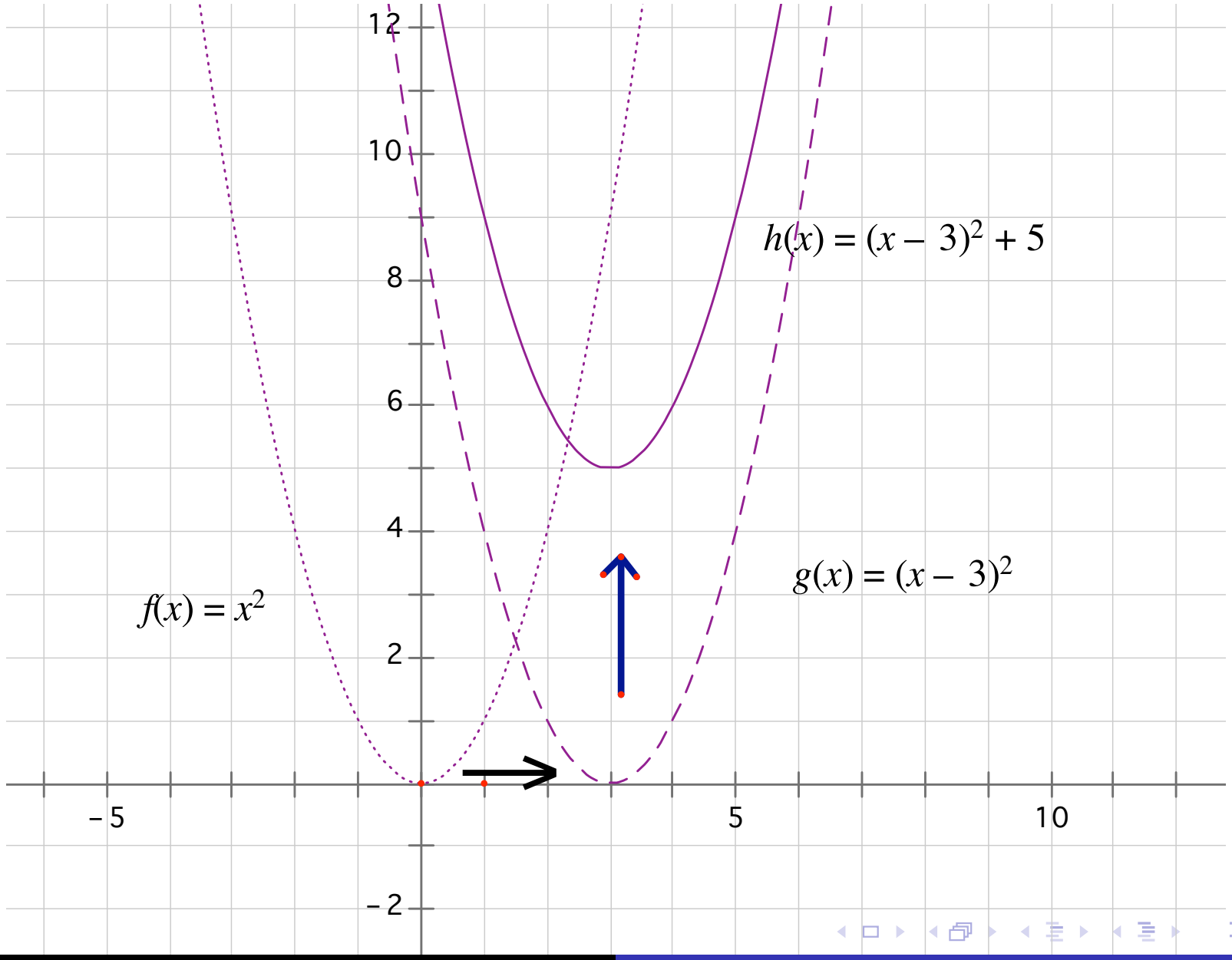

**Example** Sketch the graph of the equation $y = x^2 - 6x + 14$.

- $y = x^2 - 6x + 14 = \left[x^2 - 6x + \left(\frac{-6}{2}\right)^2\right] - \left(\frac{-6}{2}\right)^2 + 14$
- $= [x - 6x + 9] + 5 = (x - 3)^2 + 5$
- To graph this equation, we shift the graph of $y = x^2$, first by three units to the right and then five units upwards.

# $y = (x-3)^2 + 5$

# Stretching, Compressing and Reflecting Graphs

**VERTICAL AND HORIZONTAL STRETCHING AND REFLECTING** Suppose $c > 1$. To obtain the graph of

$y = cf(x)$, stretch the graph of $y = f(x)$ vertically by a factor of $c$

$y = (1/c)f(x)$, compress the graph of $y = f(x)$ vertically by a factor of $c$

$y = f(cx)$, compress the graph of $y = f(x)$ horizontally by a factor of $c$

$y = f(x/c)$, stretch the graph of $y = f(x)$ horizontally by a factor of $c$

$y = -f(x)$, reflect the graph of $y = f(x)$ about the $x$-axis

$y = f(-x)$, reflect the graph of $y = f(x)$ about the $y$-axis

In the Appendix, it is demonstrated how to use these techniques to graph $y = 2\sin(4x)$.

# Increasing/Decreasing Functions

**Definition** We say a function $f(x)$ is increasing on the interval $[a, b]$, if the graph is moving upwards from left to right. Algebraically, this amounts to the statement:
A function $f$ is called **increasing** on the interval $[a, b]$ if $f(x_1) < f(x_2)$ for any two numbers $x_1$ and $x_2$ with $a \leq x_1 < x_2 \leq b$.
Similarly we say the function $f(x)$ is decreasing on the interval $[a, b]$ if the graph of $f$ is moving downwards from left to right on that interval
or A function $f$ is **decreasing** on the interval $[a, b]$ if $f(x_1) > f(x_2)$ for any two numbers $x_1$ and $x_2$ with $a \leq x_1 < x_2 \leq b$.

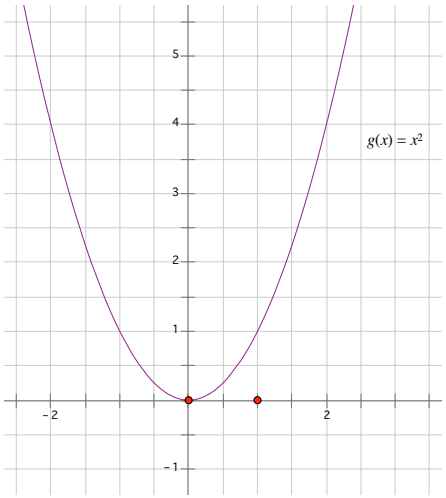

**Example** Use the graph of $y = x^2$ to find the intervals where $f$ is increasing and decreasing.

# Increasing/Decreasing Functions

**Definition** We say a function $f(x)$ is increasing on the interval $[a, b]$, if the graph is moving upwards from left to right. Algebraically, this amounts to the statement:
A function $f$ is called **increasing** on the interval $[a, b]$ if $f(x_1) < f(x_2)$ for any two numbers $x_1$ and $x_2$ with $a \leq x_1 < x_2 \leq b$.
Similarly we say the function $f(x)$ is decreasing on the interval $[a, b]$ if the graph of $f$ is moving downwards from left to right on that interval
or A function $f$ is **decreasing** on the interval $[a, b]$ if $f(x_1) > f(x_2)$ for any two numbers $x_1$ and $x_2$ with $a \leq x_1 < x_2 \leq b$.

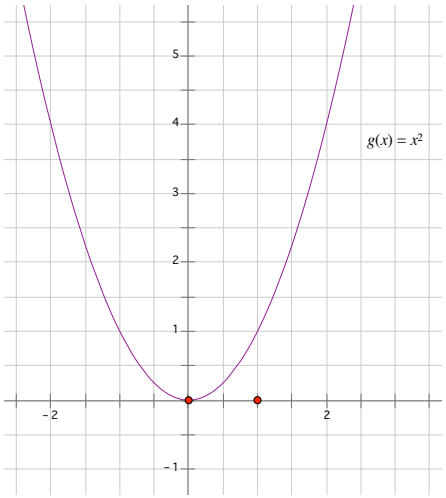

**Example** Use the graph of $y = x^2$ to find the intervals where $f$ is increasing and decreasing.

- The graph is decreasing on the interval $(-\infty, 0]$.

# Increasing/Decreasing Functions

**Definition** We say a function $f(x)$ is increasing on the interval $[a, b]$, if the graph is moving upwards from left to right. Algebraically, this amounts to the statement:
A function $f$ is called **increasing** on the interval $[a, b]$ if $f(x_1) < f(x_2)$ for any two numbers $x_1$ and $x_2$ with $a \leq x_1 < x_2 \leq b$.
Similarly we say the function $f(x)$ is decreasing on the interval $[a, b]$ if the graph of $f$ is moving downwards from left to right on that interval
or A function $f$ is **decreasing** on the interval $[a, b]$ if $f(x_1) > f(x_2)$ for any two numbers $x_1$ and $x_2$ with $a \leq x_1 < x_2 \leq b$.

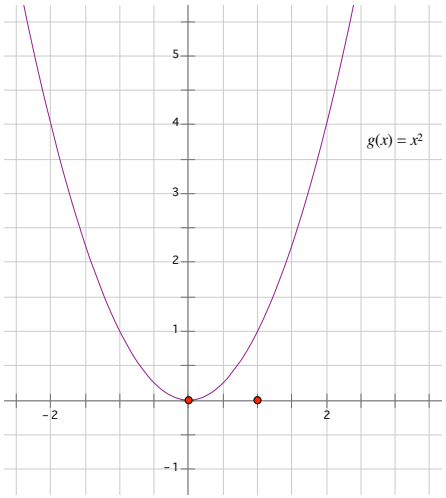

**Example** Use the graph of $y = x^2$ to find the intervals where $f$ is increasing and decreasing.

- The graph is decreasing on the interval $(-\infty, 0]$.
- The graph is increasing on the interval $(-\infty, 0]$.

# Operations on Functions

As well as being able to add, subtract, multiply and divide functions, we can form the composition of two functions $f$ and $g$.

**Definition** Given two functions $f$ and $g$, the composite function $f \circ g$ is defined by

$$(f \circ g)(x) = f(g(x)).$$

**The domain of** $f \circ g$ is the set of all $x$ such that

1. $x$ is in the domain of $g$ and
2. $g(x)$ is in the domain of $f$

It is implicit in the definition of the function, that we first calculate $g(x)$ and then apply $f$ to the result. Hence any $x$ in the domain must satisfy the above two conditions.

(When calculating the domain, calculating just the formula for $f \circ g$ or $g \circ f$ can be misleading)

# $(f \circ g)(x)$

**Example** If $f(x) = \sqrt{x}$ and $g(x) = x^2 + 1$,
then $(f \circ g)(x) = f(g(x)) = f(x^2 + 1) = \sqrt{x^2 + 1}$.
On the other hand, $(g \circ f)(x) = g(f(x)) = g(\sqrt{x}) = (\sqrt{x})^2 + 1 = x + 1$.
The domain of $f$ is $\{x \in \mathbb{R} | x \geq 0\}$ and the domain of $g$ is the set of all real numbers.
The <u>domain of $(f \circ g)(x)$</u> is the set of all $x$ such that

The <u>domain of $(g \circ f)(x)$</u> is the set of all $x$ such that

# $(f \circ g)(x)$

**Example** If $f(x) = \sqrt{x}$ and $g(x) = x^2 + 1$,
then $(f \circ g)(x) = f(g(x)) = f(x^2 + 1) = \sqrt{x^2 + 1}$.
On the other hand, $(g \circ f)(x) = g(f(x)) = g(\sqrt{x}) = (\sqrt{x})^2 + 1 = x + 1$.
The domain of $f$ is $\{x \in \mathbb{R} | x \geq 0\}$ and the domain of $g$ is the set of all real numbers.
The <u>domain of $(f \circ g)(x)$</u> is the set of all $x$ such that

- 1. $x$ is in the domain of $g(x) = x^2 + 1 \quad -> \quad x$ is any real number AND

The <u>domain of $(g \circ f)(x)$</u> is the set of all $x$ such that

# $(f \circ g)(x)$

**Example** If $f(x) = \sqrt{x}$ and $g(x) = x^2 + 1$,
then $(f \circ g)(x) = f(g(x)) = f(x^2 + 1) = \sqrt{x^2 + 1}$.
On the other hand, $(g \circ f)(x) = g(f(x)) = g(\sqrt{x}) = (\sqrt{x})^2 + 1 = x + 1$.
The domain of $f$ is $\{x \in \mathbb{R} | x \geq 0\}$ and the domain of $g$ is the set of all real numbers.
The <u>domain of $(f \circ g)(x)$</u> is the set of all $x$ such that

- 1. $x$ is in the domain of $g(x) = x^2 + 1 \quad -> \quad x$ is any real number AND
- 2. $g(x)$ is in the domain of $f \quad -> \quad g(x) = x^2 + 1 \geq 0 \quad -> \quad$ this is true for any real number $x$.

The <u>domain of $(g \circ f)(x)$</u> is the set of all $x$ such that

# $(f \circ g)(x)$

**Example** If $f(x) = \sqrt{x}$ and $g(x) = x^2 + 1$,
then $(f \circ g)(x) = f(g(x)) = f(x^2 + 1) = \sqrt{x^2 + 1}$.
On the other hand, $(g \circ f)(x) = g(f(x)) = g(\sqrt{x}) = (\sqrt{x})^2 + 1 = x + 1$.
The domain of $f$ is $\{x \in \mathbb{R} | x \geq 0\}$ and the domain of $g$ is the set of all real numbers.
The <u>domain of $(f \circ g)(x)$</u> is the set of all $x$ such that

- 1. $x$ is in the domain of $g(x) = x^2 + 1 \quad -> \quad x$ is any real number AND
- 2. $g(x)$ is in the domain of $f \quad -> \quad g(x) = x^2 + 1 \geq 0 \quad -> \quad$ this is true for any real number $x$.
- Hence the domain of $f \circ g$ is the set of all real numbers, $\mathbb{R}$.

The <u>domain of $(g \circ f)(x)$</u> is the set of all $x$ such that

# $(f \circ g)(x)$

**Example** If $f(x) = \sqrt{x}$ and $g(x) = x^2 + 1$,
then $(f \circ g)(x) = f(g(x)) = f(x^2 + 1) = \sqrt{x^2 + 1}$.
On the other hand, $(g \circ f)(x) = g(f(x)) = g(\sqrt{x}) = (\sqrt{x})^2 + 1 = x + 1$.
The domain of $f$ is $\{x \in \mathbb{R} | x \geq 0\}$ and the domain of $g$ is the set of all real numbers.
The <u>domain of $(f \circ g)(x)$</u> is the set of all $x$ such that

- 1. $x$ is in the domain of $g(x) = x^2 + 1 \quad -> \quad x$ is any real number AND
- 2. $g(x)$ is in the domain of $f \quad -> \quad g(x) = x^2 + 1 \geq 0 \quad -> \quad$ this is true for any real number $x$.
- Hence the domain of $f \circ g$ is the set of all real numbers, $\mathbb{R}$.

The <u>domain of $(g \circ f)(x)$</u> is the set of all $x$ such that

- 1. $x$ is in the domain of $f \quad -> \quad x \geq 0 \quad$ AND

# $(f \circ g)(x)$

**Example** If $f(x) = \sqrt{x}$ and $g(x) = x^2 + 1$,
then $(f \circ g)(x) = f(g(x)) = f(x^2 + 1) = \sqrt{x^2 + 1}$.
On the other hand, $(g \circ f)(x) = g(f(x)) = g(\sqrt{x}) = (\sqrt{x})^2 + 1 = x + 1$.
The domain of $f$ is $\{x \in \mathbb{R} | x \geq 0\}$ and the domain of $g$ is the set of all real numbers.
The <u>domain of $(f \circ g)(x)$</u> is the set of all $x$ such that

- 1. $x$ is in the domain of $g(x) = x^2 + 1 \quad -> \quad x$ is any real number AND
- 2. $g(x)$ is in the domain of $f \quad -> \quad g(x) = x^2 + 1 \geq 0 \quad -> \quad$ this is true for any real number $x$.
- Hence the domain of $f \circ g$ is the set of all real numbers, $\mathbb{R}$.

The <u>domain of $(g \circ f)(x)$</u> is the set of all $x$ such that

- 1. $x$ is in the domain of $f \quad -> \quad x \geq 0 \quad$ AND
- 2. $f(x)$ is in the domain of $g \quad -> \quad \sqrt{x}$ is a real number $\quad -> \quad$ this is true for all $x \geq 0$.

# $(f \circ g)(x)$

**Example** If $f(x) = \sqrt{x}$ and $g(x) = x^2 + 1$,
then $(f \circ g)(x) = f(g(x)) = f(x^2 + 1) = \sqrt{x^2 + 1}$.
On the other hand, $(g \circ f)(x) = g(f(x)) = g(\sqrt{x}) = (\sqrt{x})^2 + 1 = x + 1$.
The domain of $f$ is $\{x \in \mathbb{R} | x \geq 0\}$ and the domain of $g$ is the set of all real numbers.
The <u>domain of $(f \circ g)(x)$</u> is the set of all $x$ such that

- 1. $x$ is in the domain of $g(x) = x^2 + 1 \quad -> \quad x$ is any real number AND
- 2. $g(x)$ is in the domain of $f \quad -> \quad g(x) = x^2 + 1 \geq 0 \quad -> \quad$ this is true for any real number $x$.
- Hence the domain of $f \circ g$ is the set of all real numbers, $\mathbb{R}$.

The <u>domain of $(g \circ f)(x)$</u> is the set of all $x$ such that

- 1. $x$ is in the domain of $f \quad -> \quad x \geq 0 \quad$ AND
- 2. $f(x)$ is in the domain of $g \quad -> \quad \sqrt{x}$ is a real number $\quad -> \quad$ this is true for all $x \geq 0$.
- Hence the domain of $g \circ f(x)$ is $\{x \in \mathbb{R} | x \geq 0\}$ despite the fact that all real numbers make sense in the final formula.

# $(f \circ g)(x)$

**Example** If $f(x) = \sqrt{x}$ and $g(x) = x^2 + 1$,
then $(f \circ g)(x) = f(g(x)) = f(x^2 + 1) = \sqrt{x^2 + 1}$.
On the other hand, $(g \circ f)(x) = g(f(x)) = g(\sqrt{x}) = (\sqrt{x})^2 + 1 = x + 1$.
The domain of $f$ is $\{x \in \mathbb{R} | x \geq 0\}$ and the domain of $g$ is the set of all real numbers.
The domain of $(f \circ g)(x)$ is the set of all $x$ such that

- 1. $x$ is in the domain of $g(x) = x^2 + 1 \quad -> \quad x$ is any real number AND
- 2. $g(x)$ is in the domain of $f \quad -> \quad g(x) = x^2 + 1 \geq 0 \quad -> \quad$ this is true for any real number $x$.
- Hence the domain of $f \circ g$ is the set of all real numbers, $\mathbb{R}$.

The domain of $(g \circ f)(x)$ is the set of all $x$ such that

- 1. $x$ is in the domain of $f \quad -> \quad x \geq 0 \quad$ AND
- 2. $f(x)$ is in the domain of $g \quad -> \quad \sqrt{x}$ is a real number $\quad -> \quad$ this is true for all $x \geq 0$.
- Hence the domain of $g \circ f(x)$ is $\{x \in \mathbb{R} | x \geq 0\}$ despite the fact that all real numbers make sense in the final formula.
- $(g \circ f)(x) = \begin{cases} x + 1 & x \geq 0 \\ \text{undefined} & \text{otherwise} \end{cases}$.

# Functions as Dance Moves

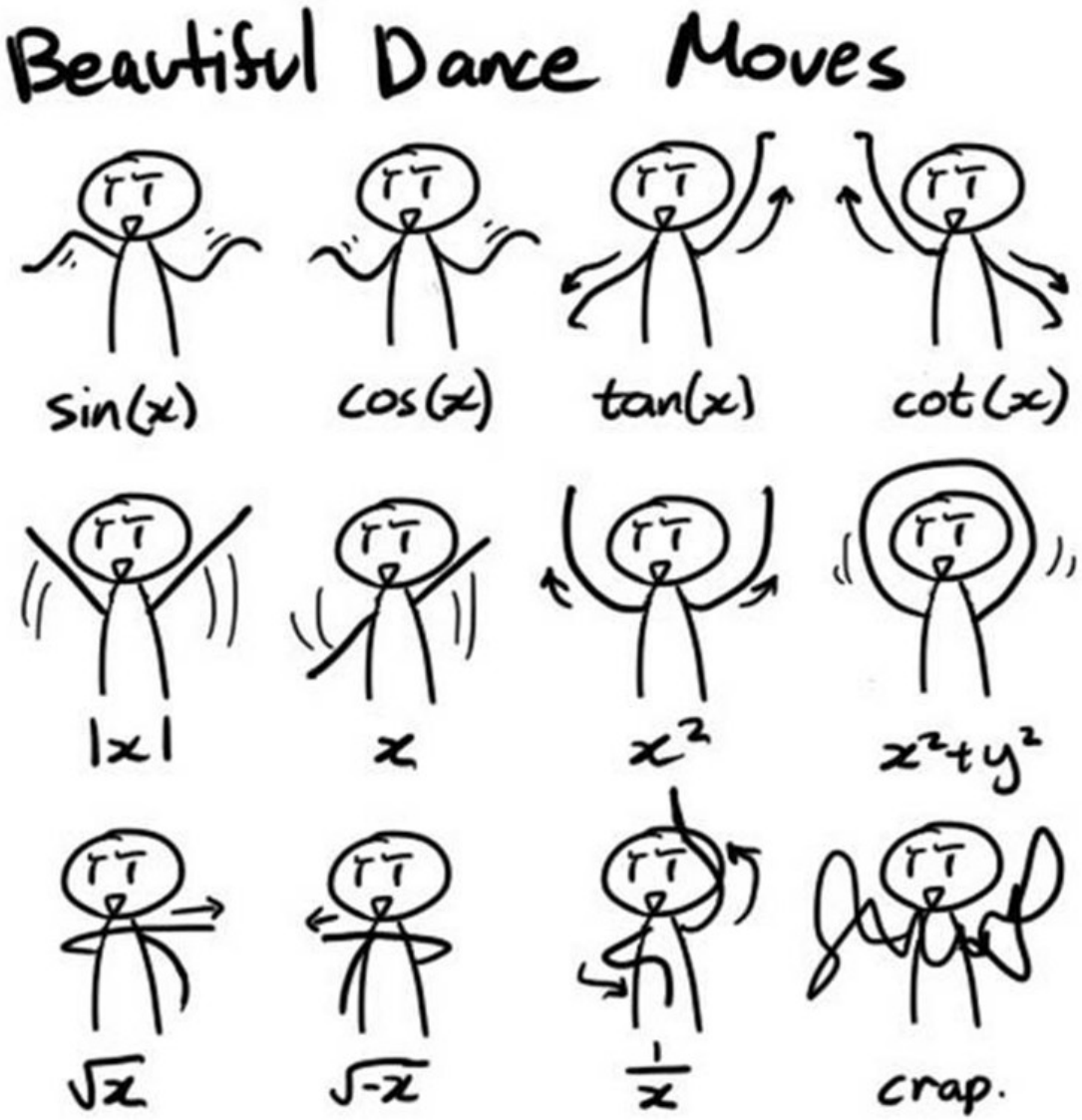